Pan of Fraction

Activity Sheet

Name: _____ Class: _____

Draw vegetables on $\frac{1}{6}$ of the pizza.

1

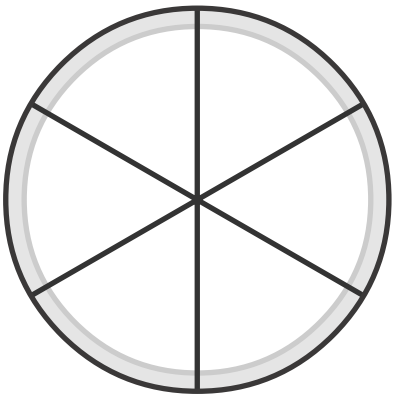

Draw vegetables on $\frac{5}{8}$ of the pizza.

2

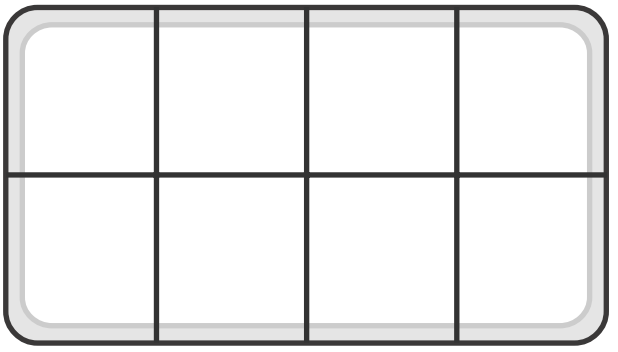

Draw vegetables on $\frac{2}{4}$ of the pizza.

3

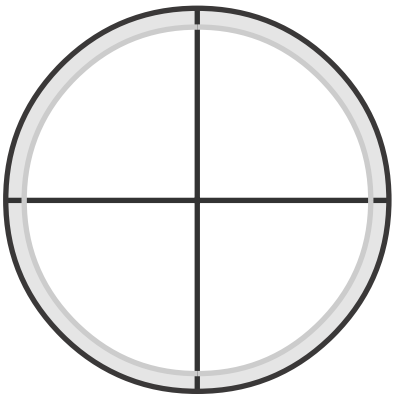

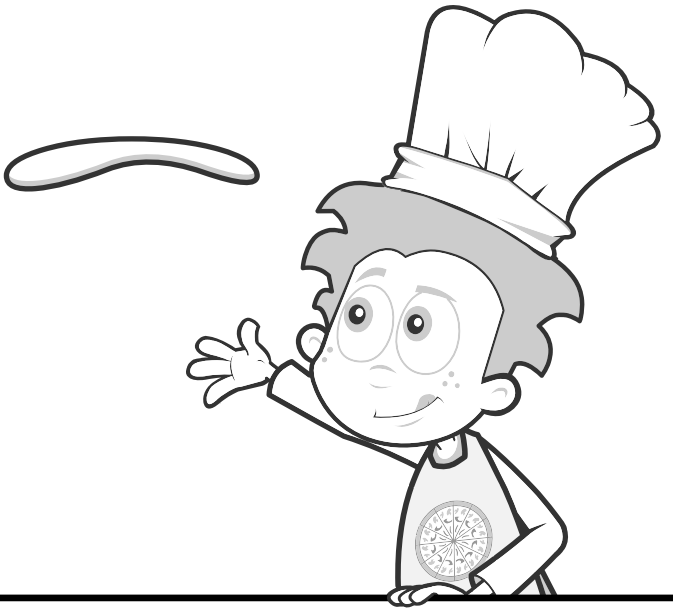

What fraction of the pizza has vegetables? Write the fraction on the line.

4

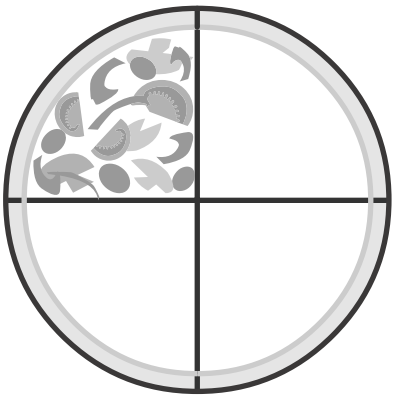

_____

5

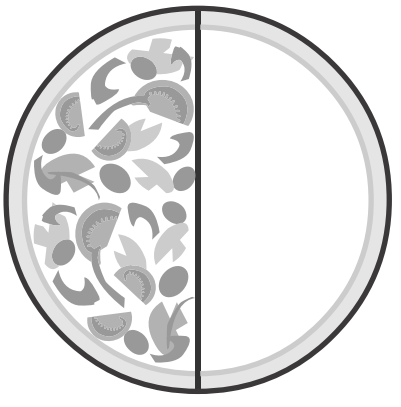

_____

6

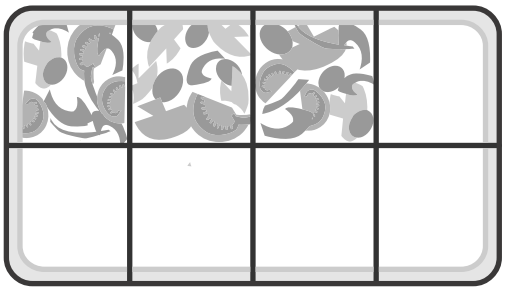

_____

7

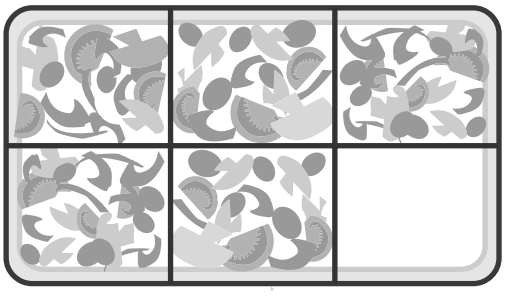

_____

© Edmentum